CLOCK FACES & PASSING TIME

NAME: DATE:

Write the amount of time that has passed for each set of times below.

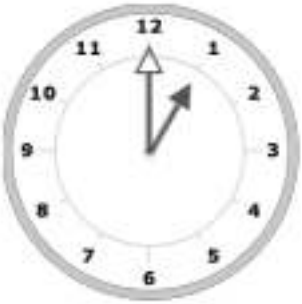

_____ p.m.

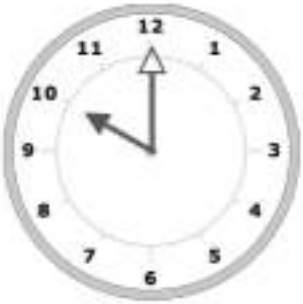

_____ p.m.

How much time has passed?

_____

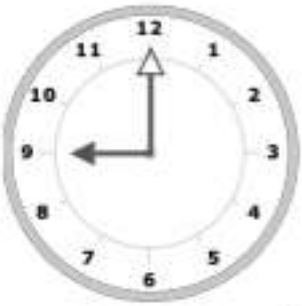

_____ a.m.

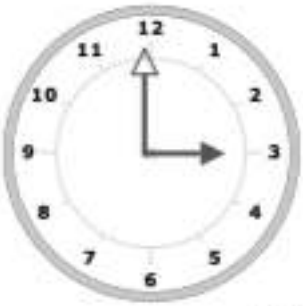

_____ p.m.

How much time has passed?

_____

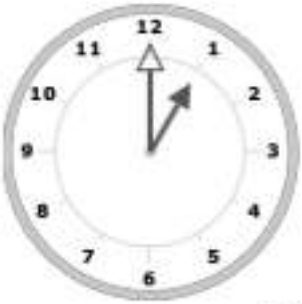

_____ p.m.

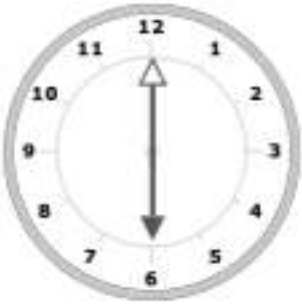

_____ p.m.

How much time has passed?

_____

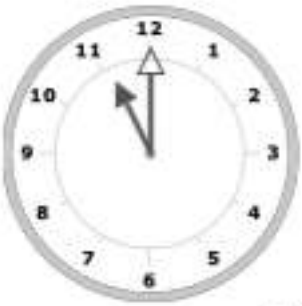

_____ a.m.

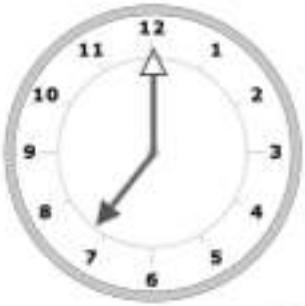

_____ p.m.

How much time has passed?

_____

WORKSHEETS.SCHOOL