FIND THE TIME

NAME: DATE:

Write the time for each pair of clocks. Then find the amount of time that has passed between the two times.

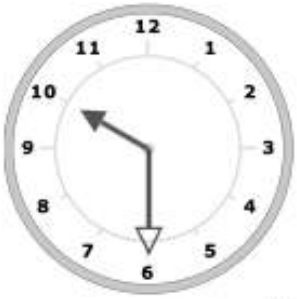

_____ p.m.

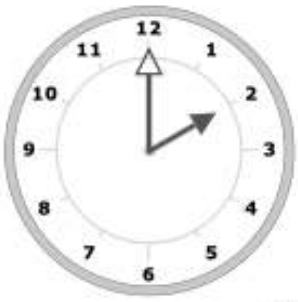

_____ p.m.

How much time has passed?

_____

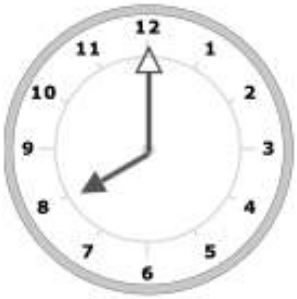

_____ a.m.

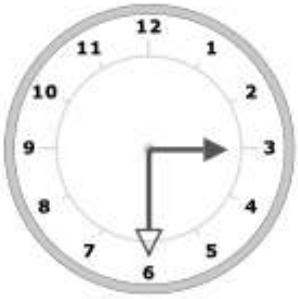

_____ p.m.

How much time has passed?

_____

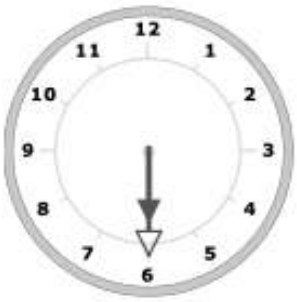

_____ p.m.

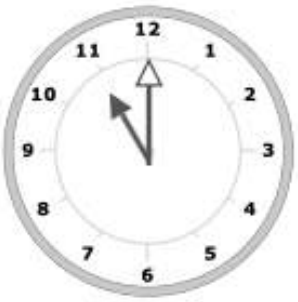

_____ p.m.

How much time has passed?

_____

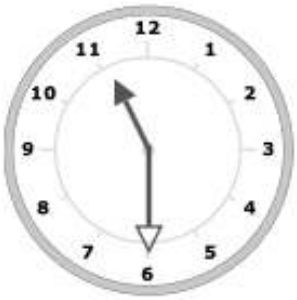

_____ a.m.

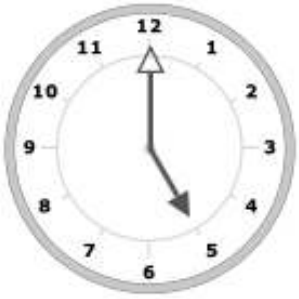

_____ p.m.

How much time has passed?

_____

WORKSHEETS.SCHOOL